Name _____

# Winter Graphing

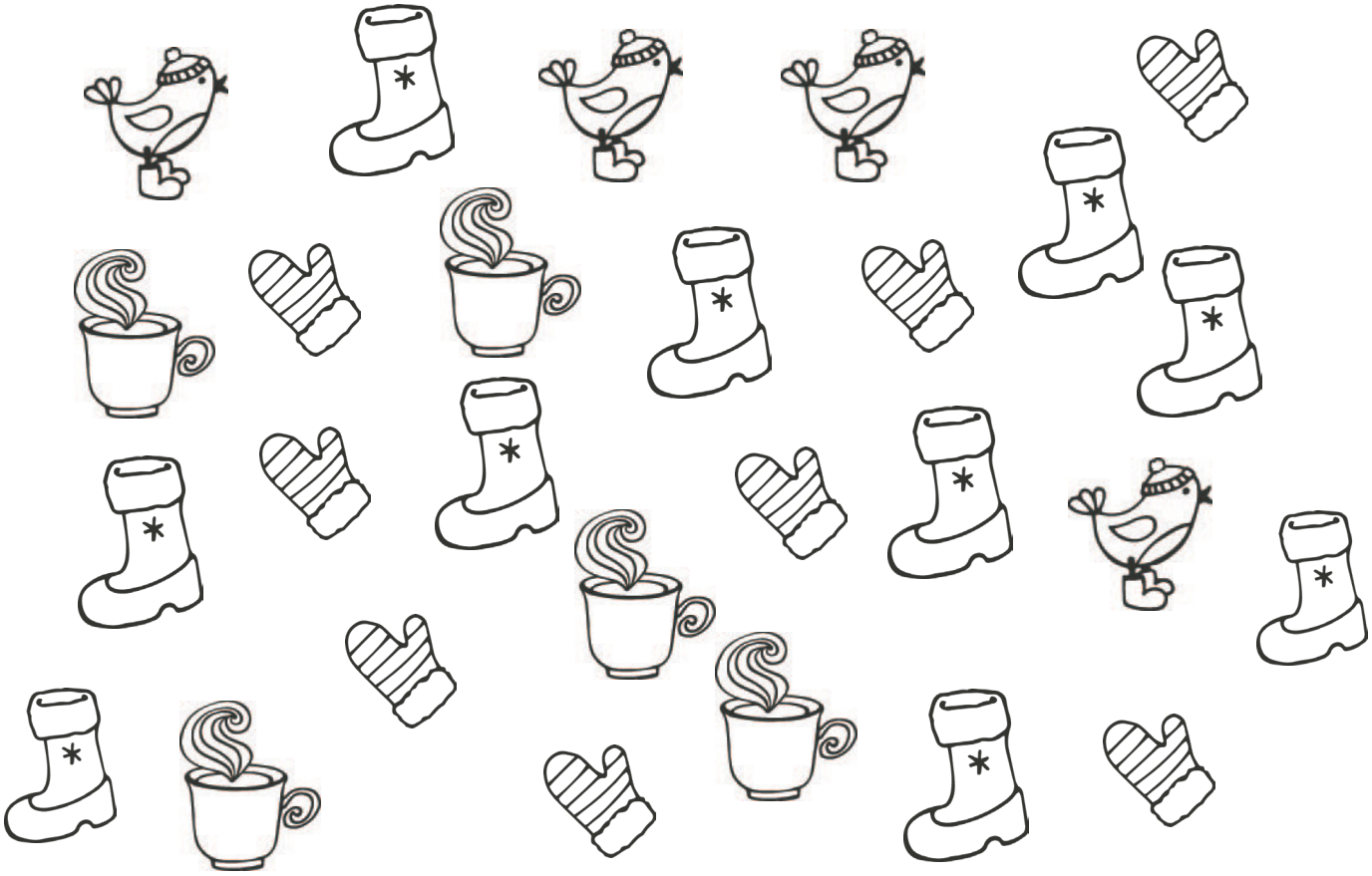

Directions: Count the number of each of the items and fill in the graph accordingly.

| | 1 | 2 | 3 | 4 | 5 | 6 | 7 | 8 | 9 | 10 |
|---|---|---|---|---|---|---|---|---|---|---|
| | | | | | | | | | | |
| | | | | | | | | | | |
| | | | | | | | | | | |
| | | | | | | | | | | |

© 2017 worksheets-to-print.com

# Winter Graphing

SOLUTION

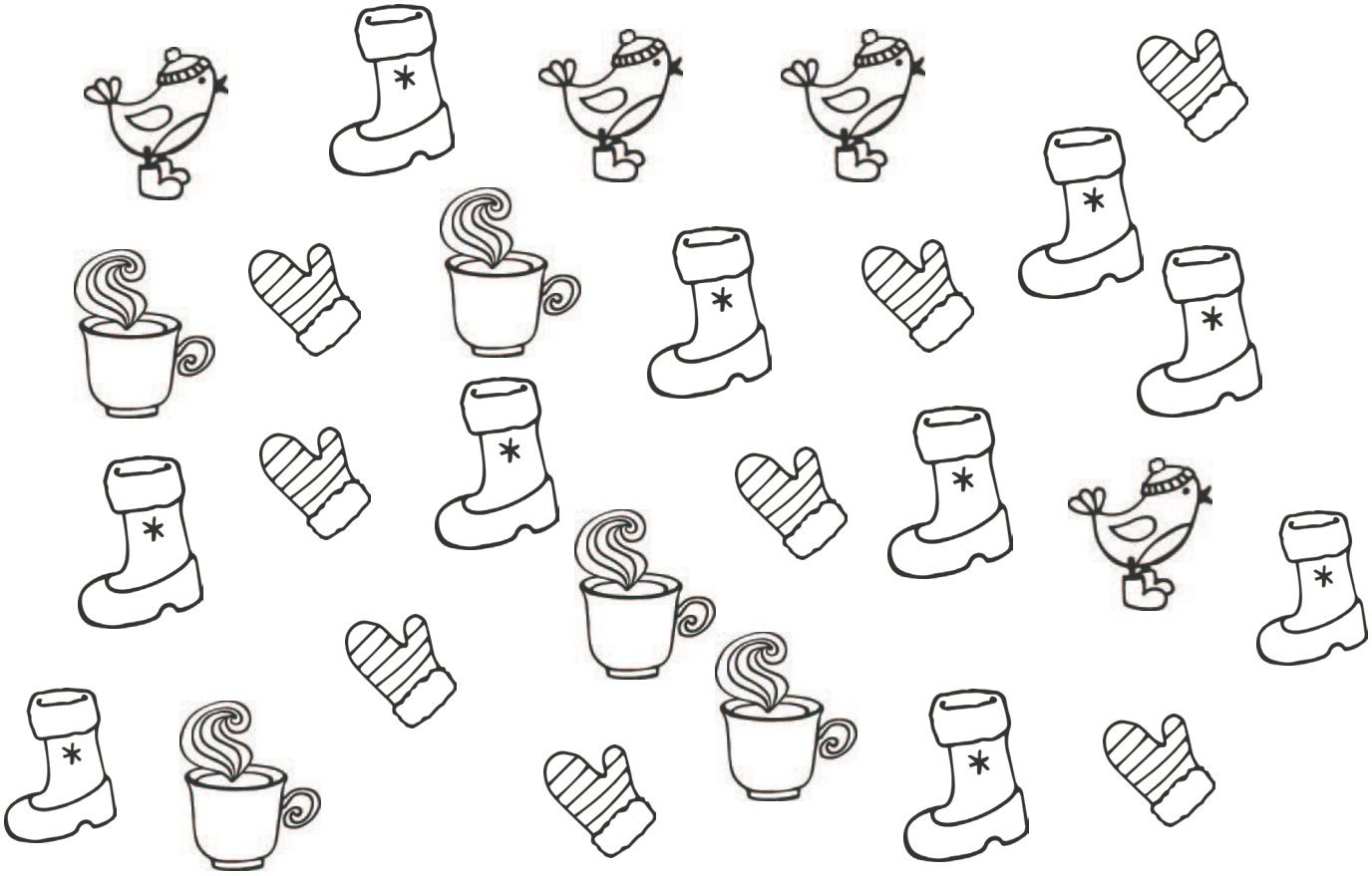

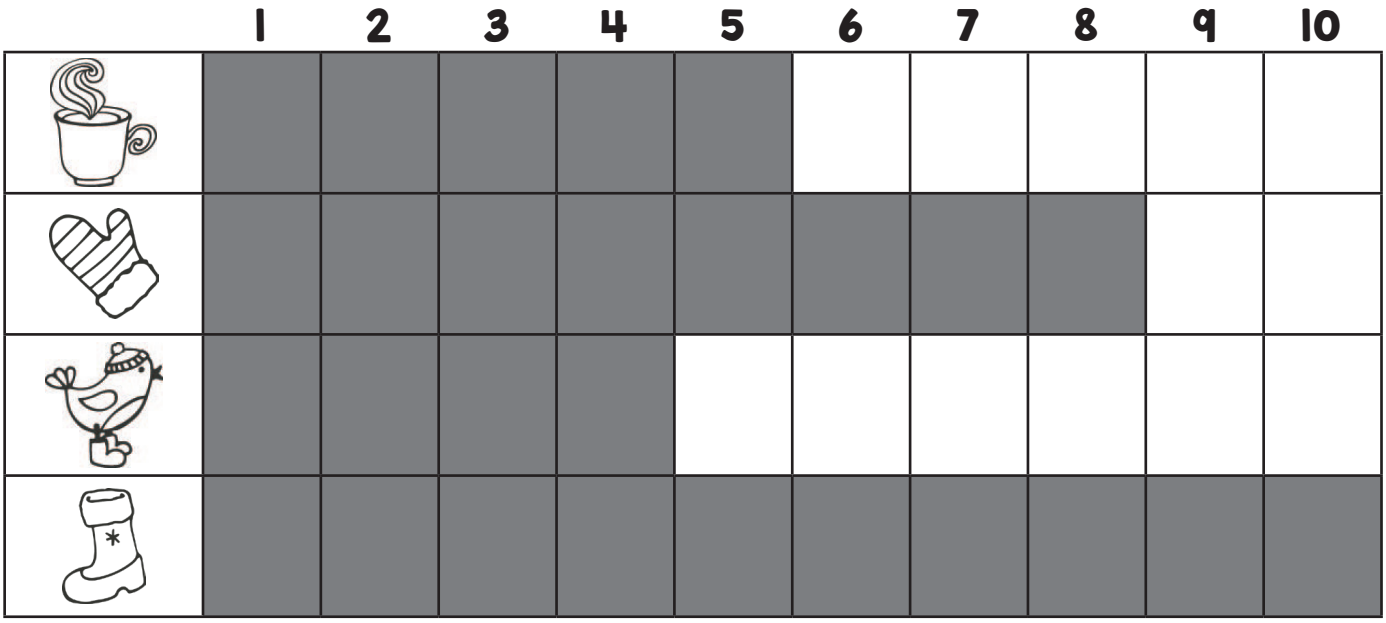


© 2017 worksheets-to-print.com