Name _____

Valentine Graphing

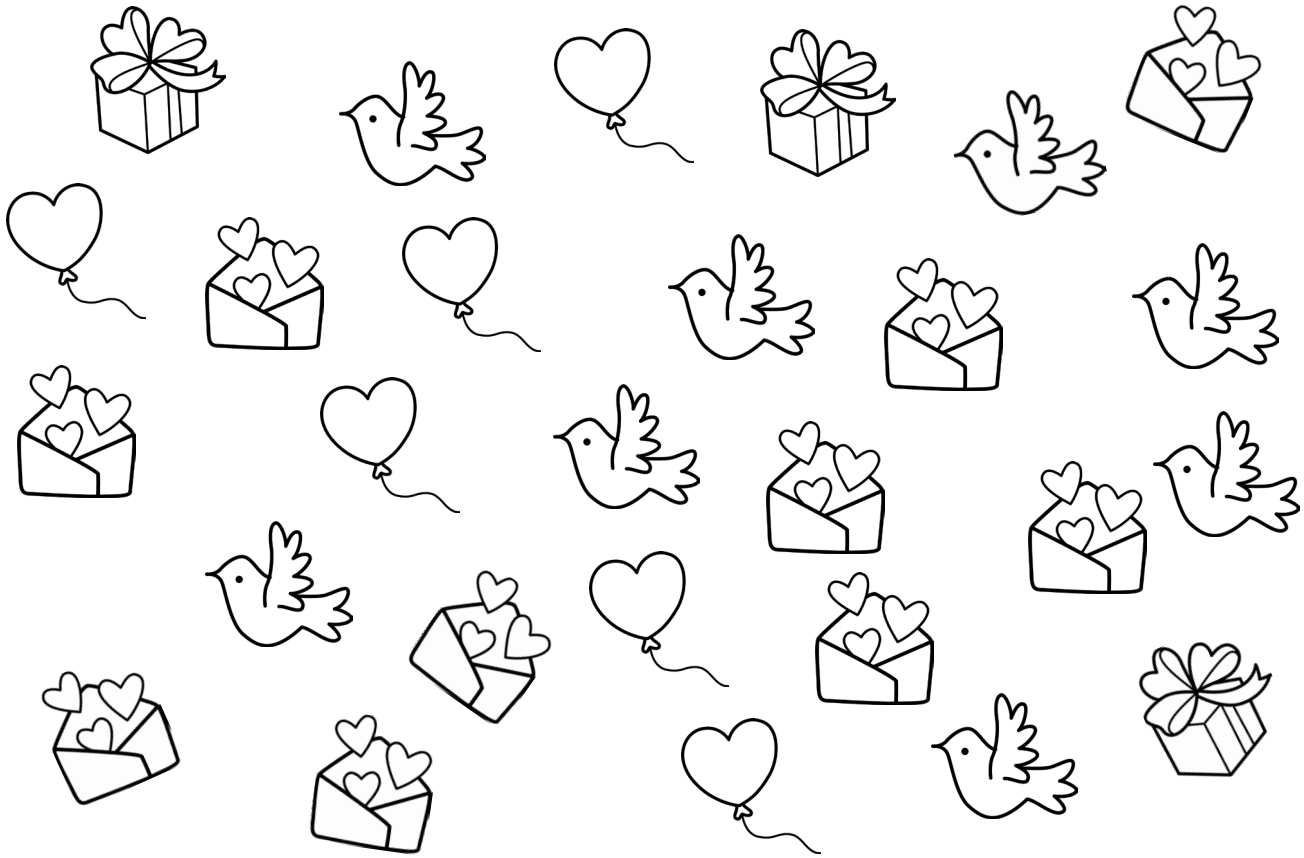

Directions: Count the number of each of the items and fill in the graph accordingly.

	1	2	3	4	5	6	7	8	9	10

© 2024 worksheets-to-print.com

Valentine Graphing

SOLUTION

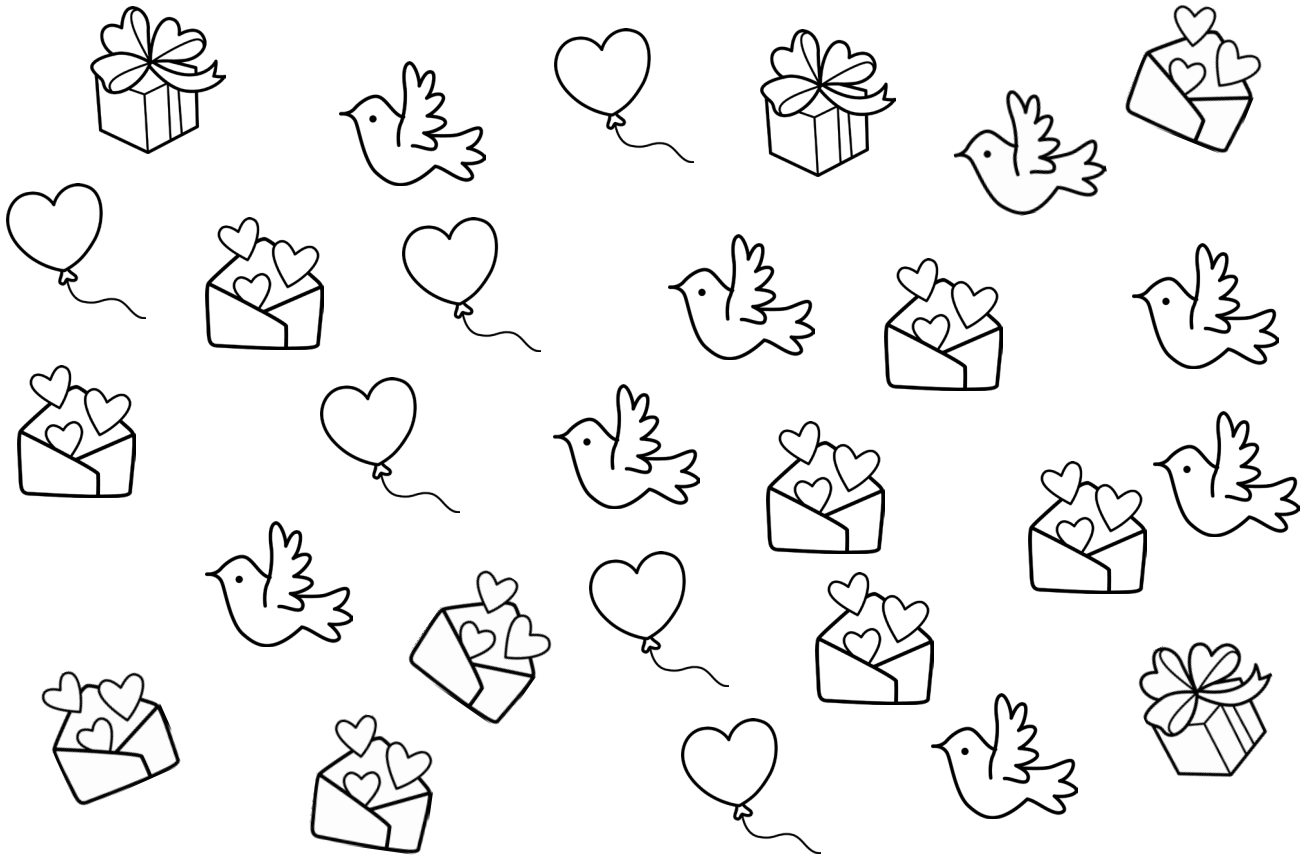

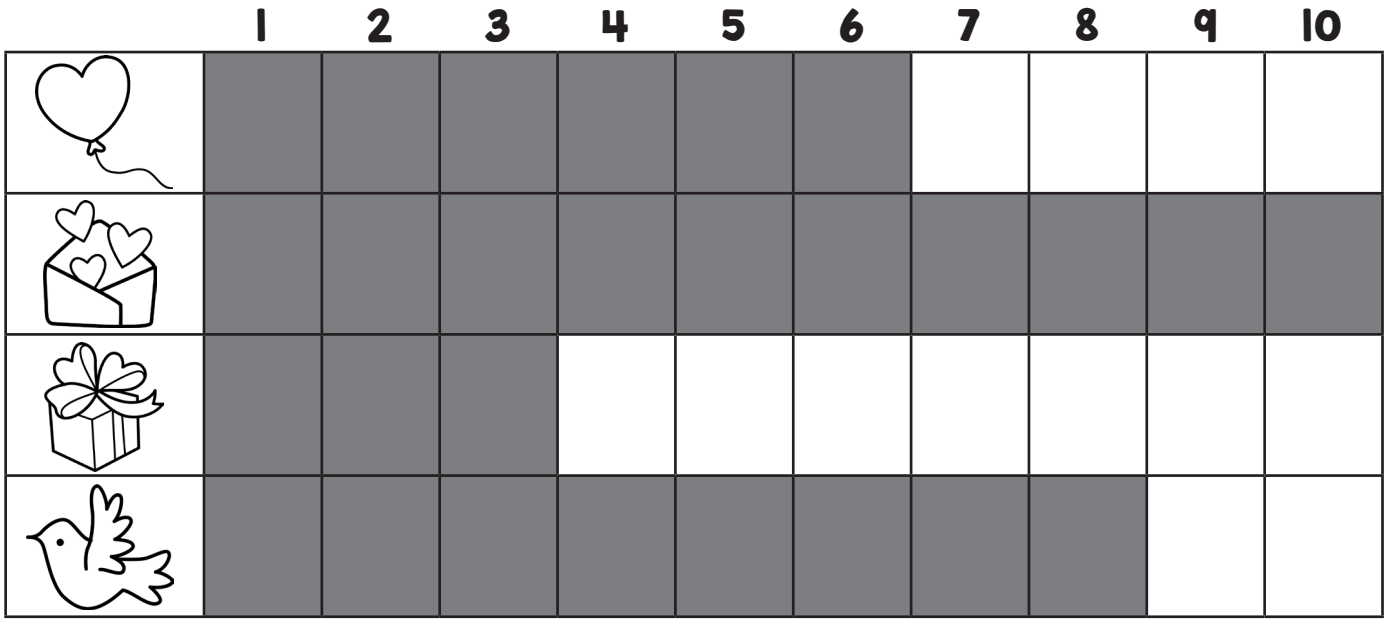

© 2024 worksheets-to-print.com