Name _____

On the Move

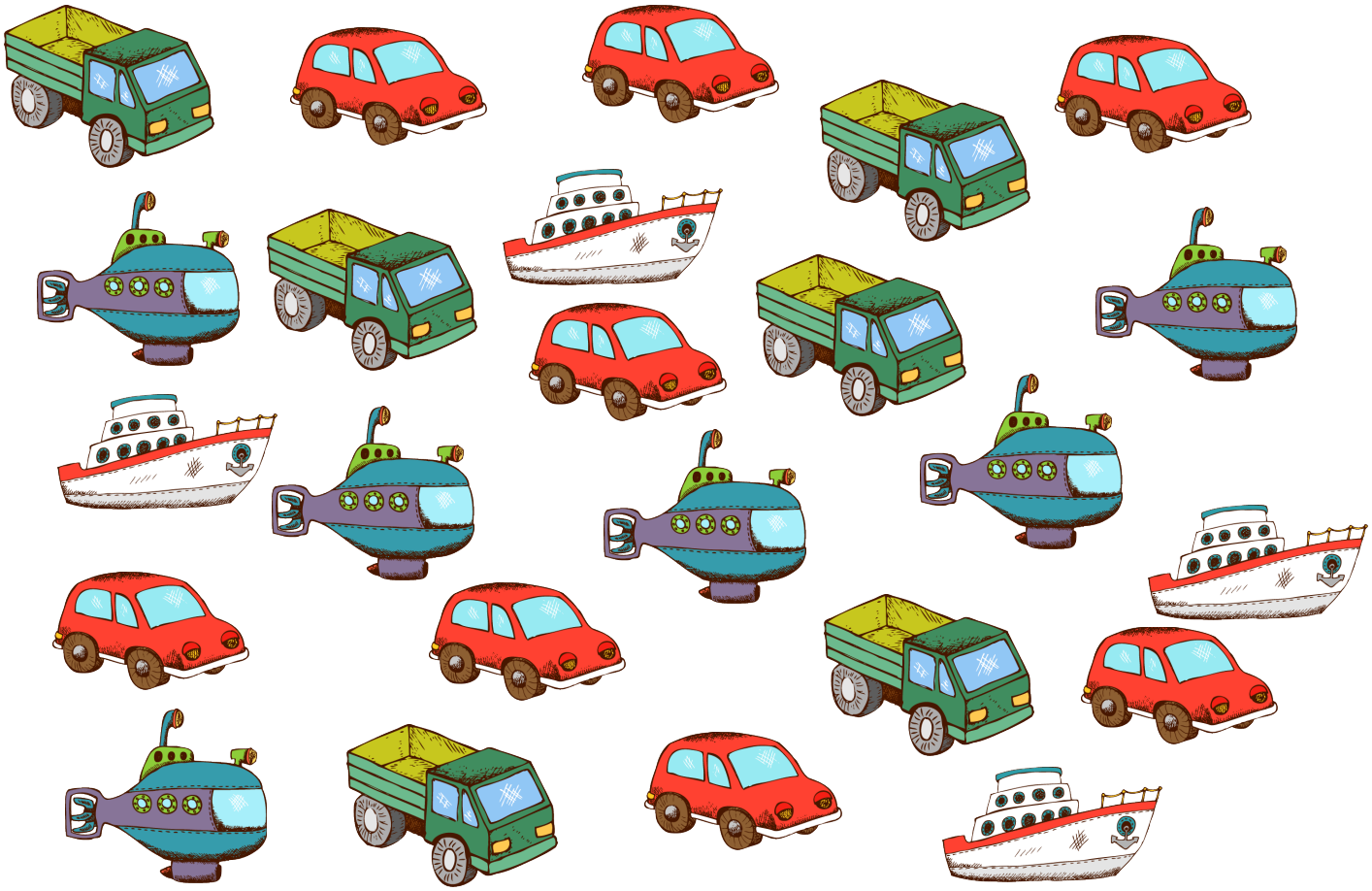

Directions: Count the number of each item and fill in the graph accordingly.

	1	2	3	4	5	6	7	8	9	10
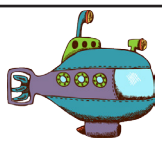										
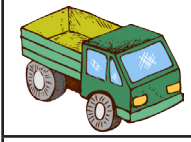										
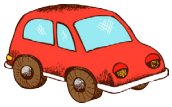										
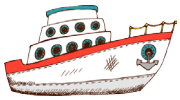										

© 2017 worksheets-to-print.com

On the Move

SOLUTION

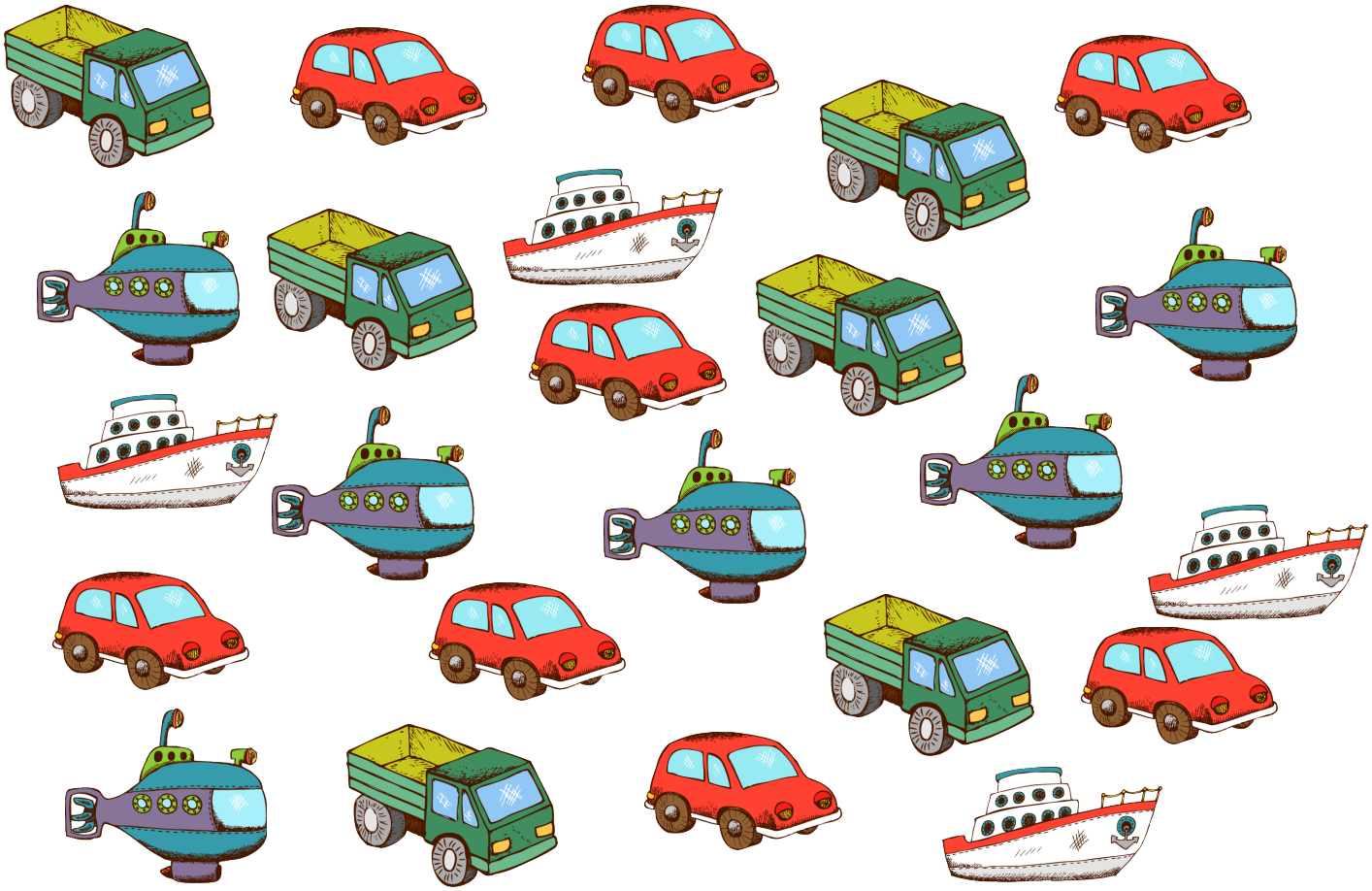

	1	2	3	4	5	6	7	8	9	10
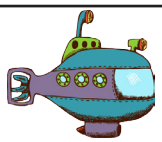	■	■	■	■	■	■				
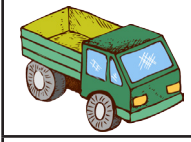	■	■	■	■	■	■				
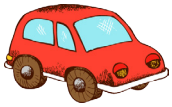	■	■	■	■	■	■	■	■		
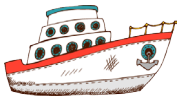	■	■	■	■						

© 2017 worksheets-to-print.com