Name _____

Spring Graphing

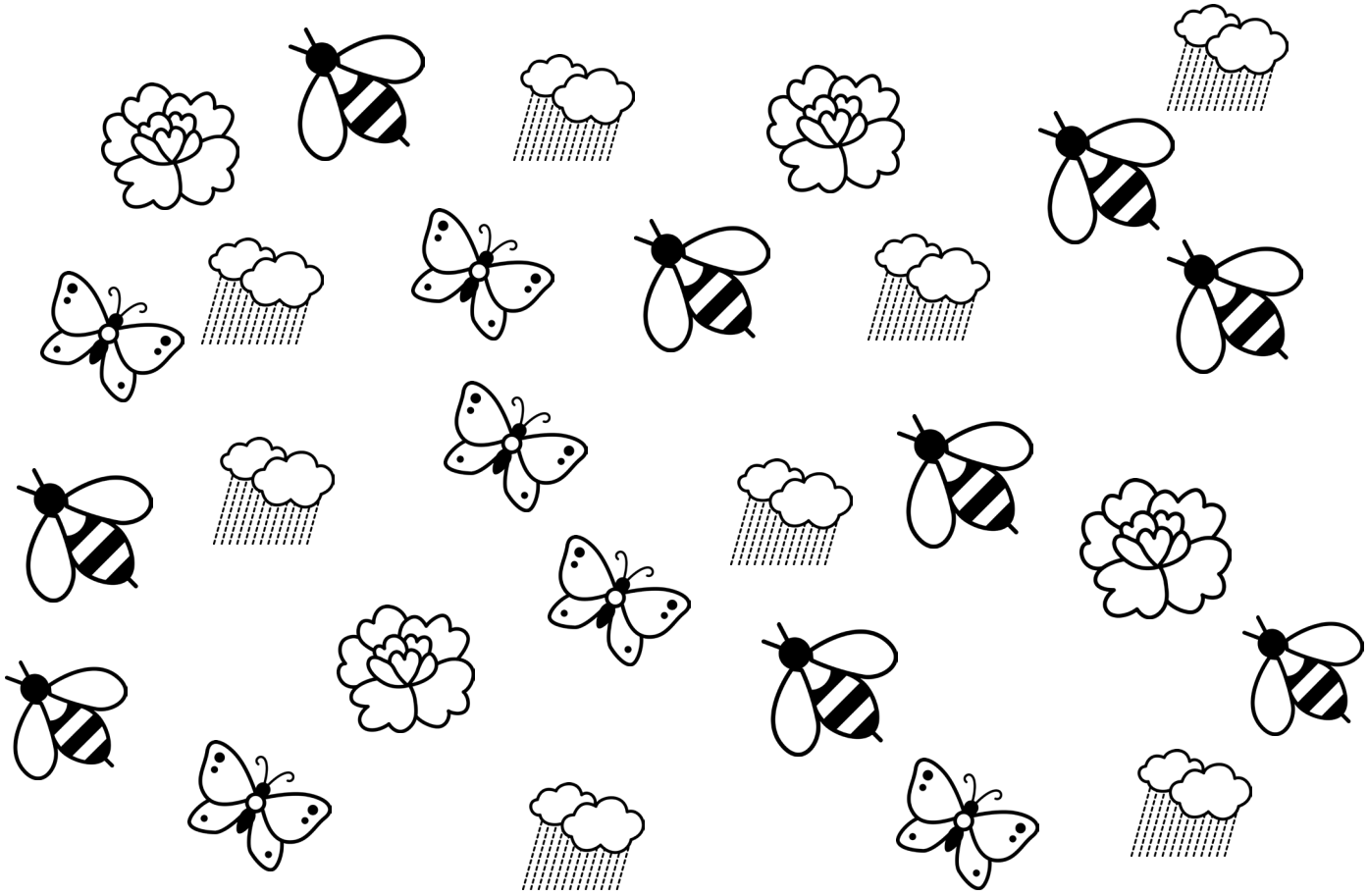

Directions: Count the number of each of the items and fill in the graph accordingly.

	1	2	3	4	5	6	7	8	9	10

© 2017 worksheets-to-print.com

Spring Graphing

SOLUTION

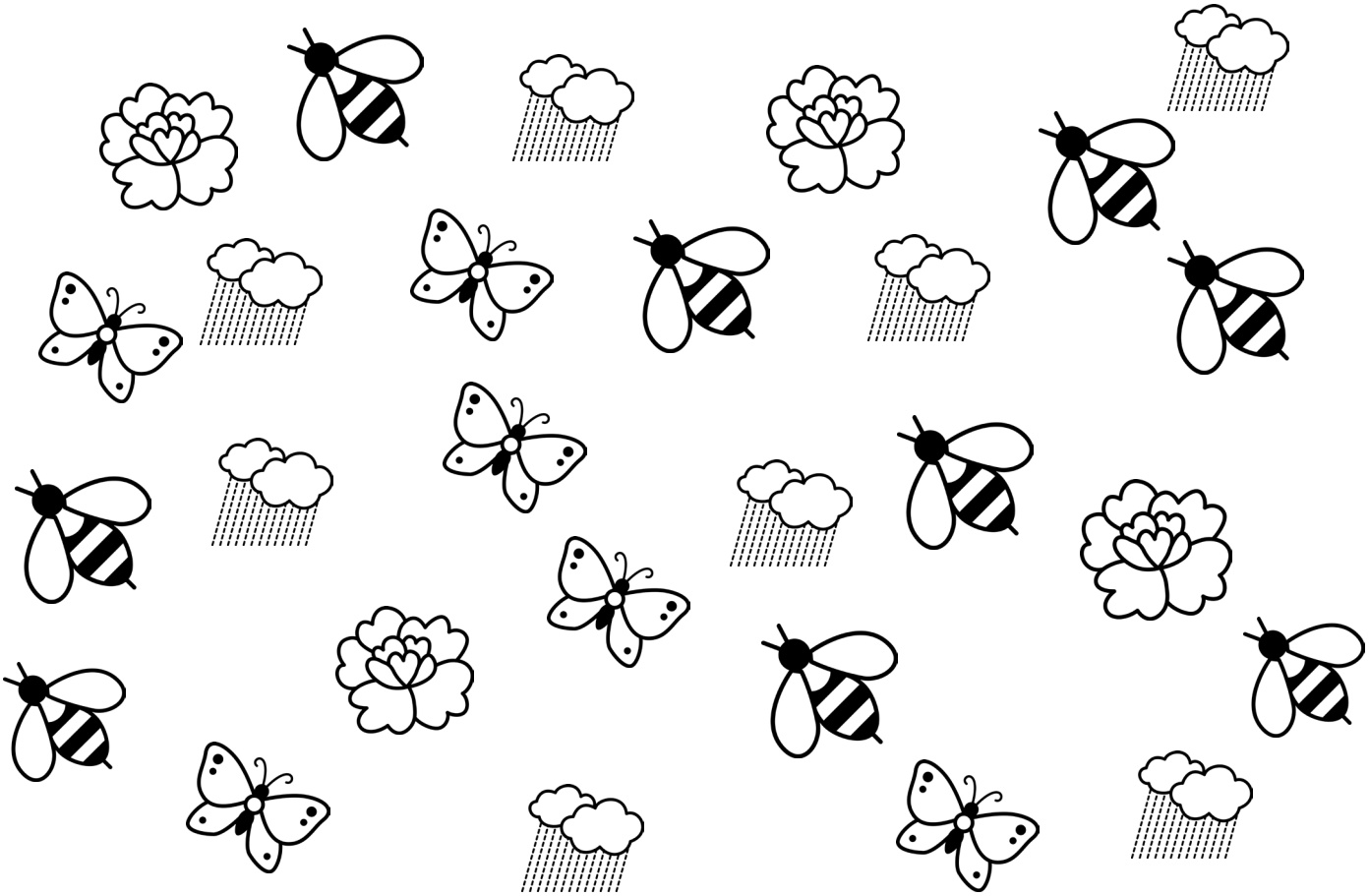

	1	2	3	4	5	6	7	8	9	10
	■	■	■	■	■	■				
	■	■	■	■	■	■	■	■		
	■	■	■	■						
	■	■	■	■	■	■	■	■	■	

© 2023 worksheets-to-print.com