Name _____

Fall Counting

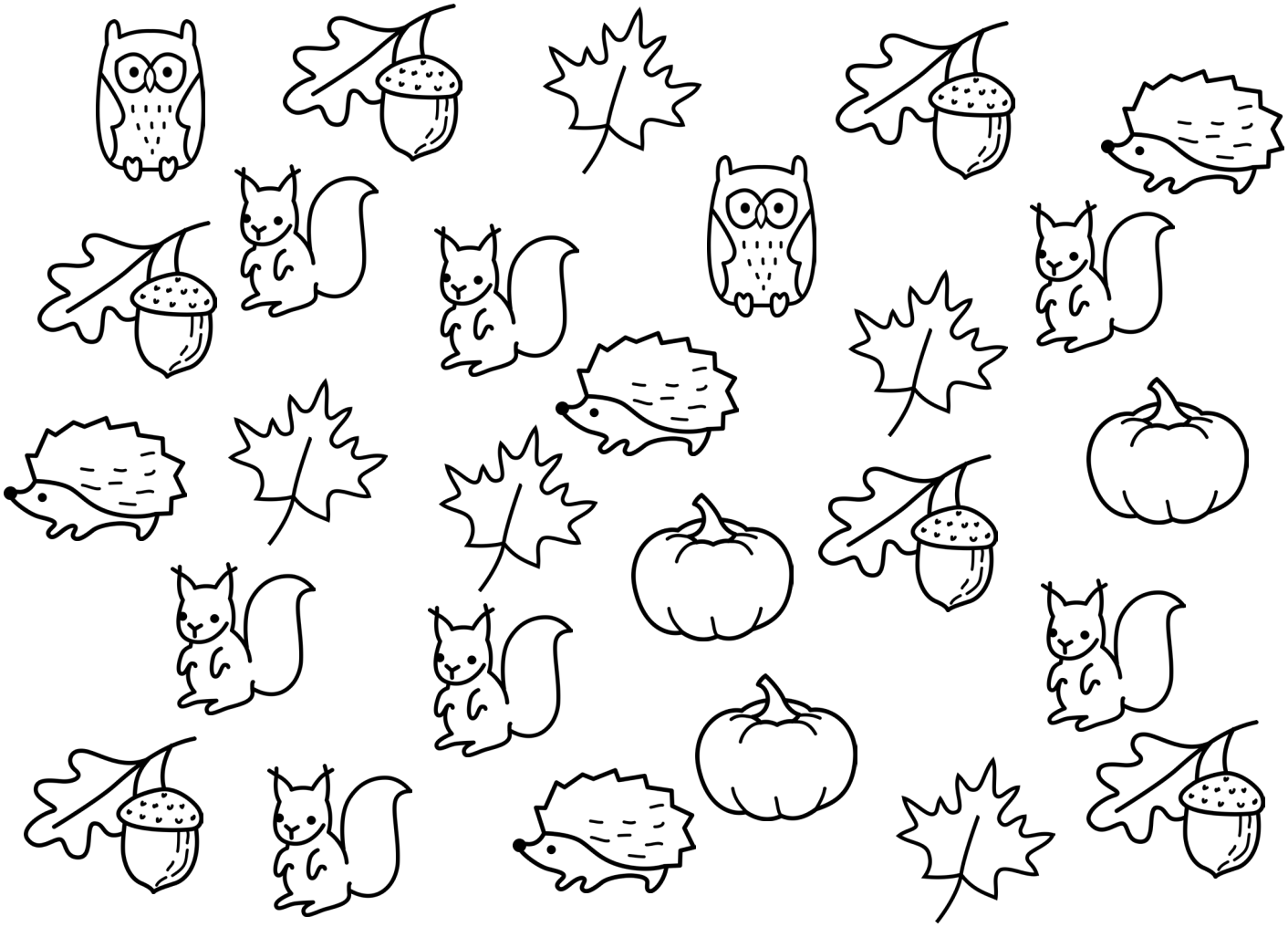

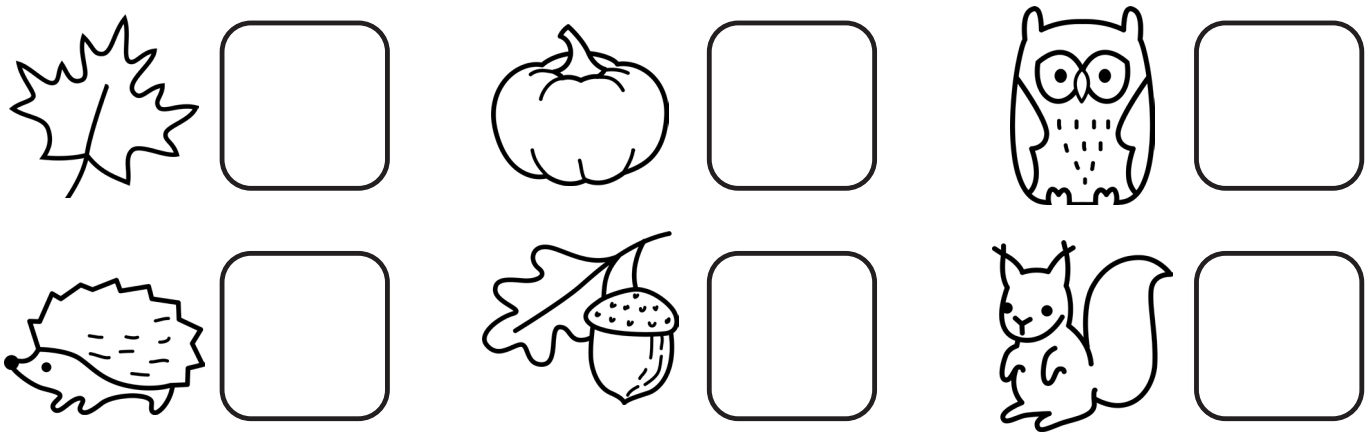

Directions: Count the number of each item above the line and write it in its box below the line.

© 2023 worksheets-to-print.com

SOLUTION

Fall Counting

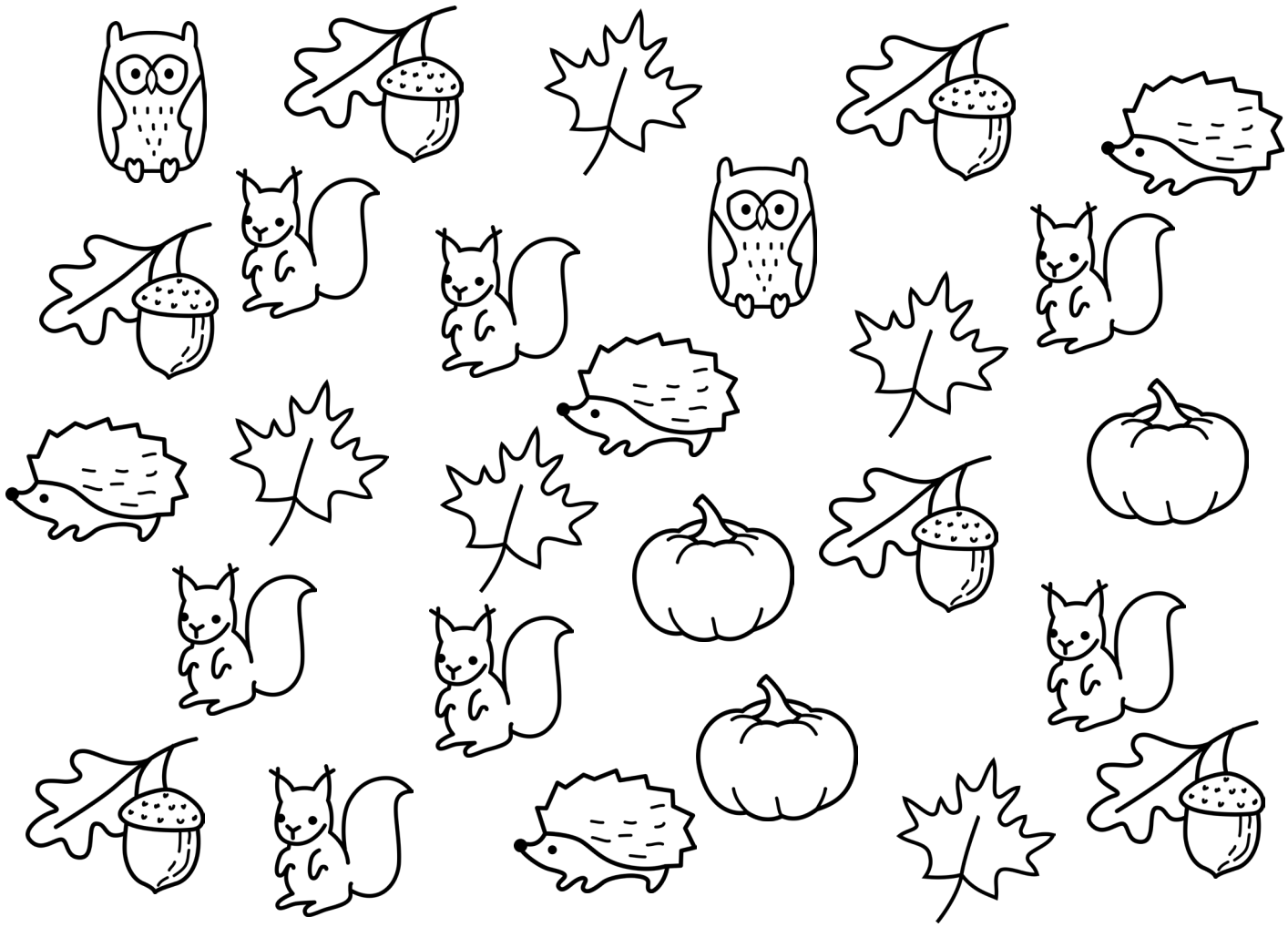

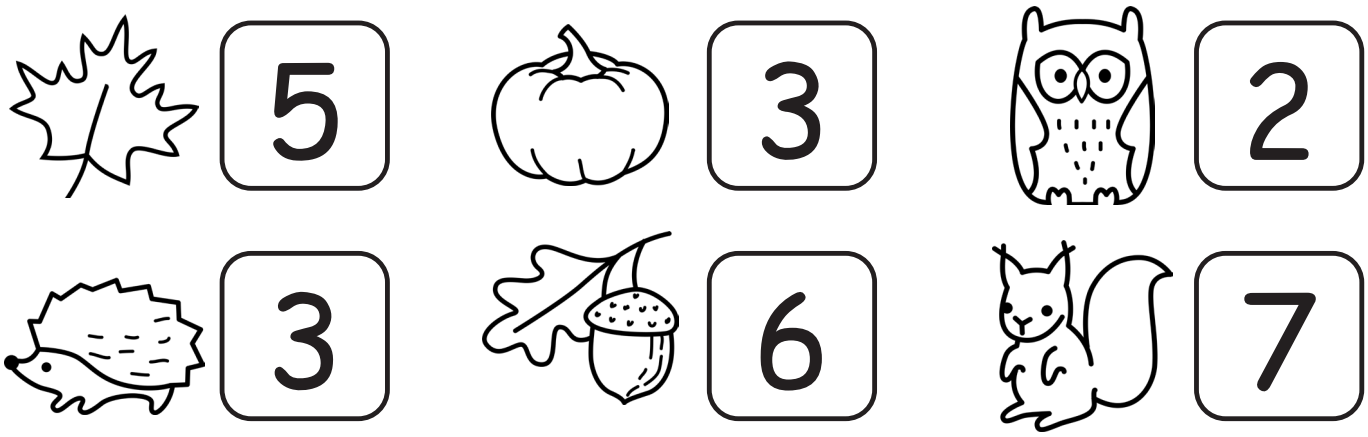

© 2023 worksheets-to-print.com