Name _____

Christmas Counting

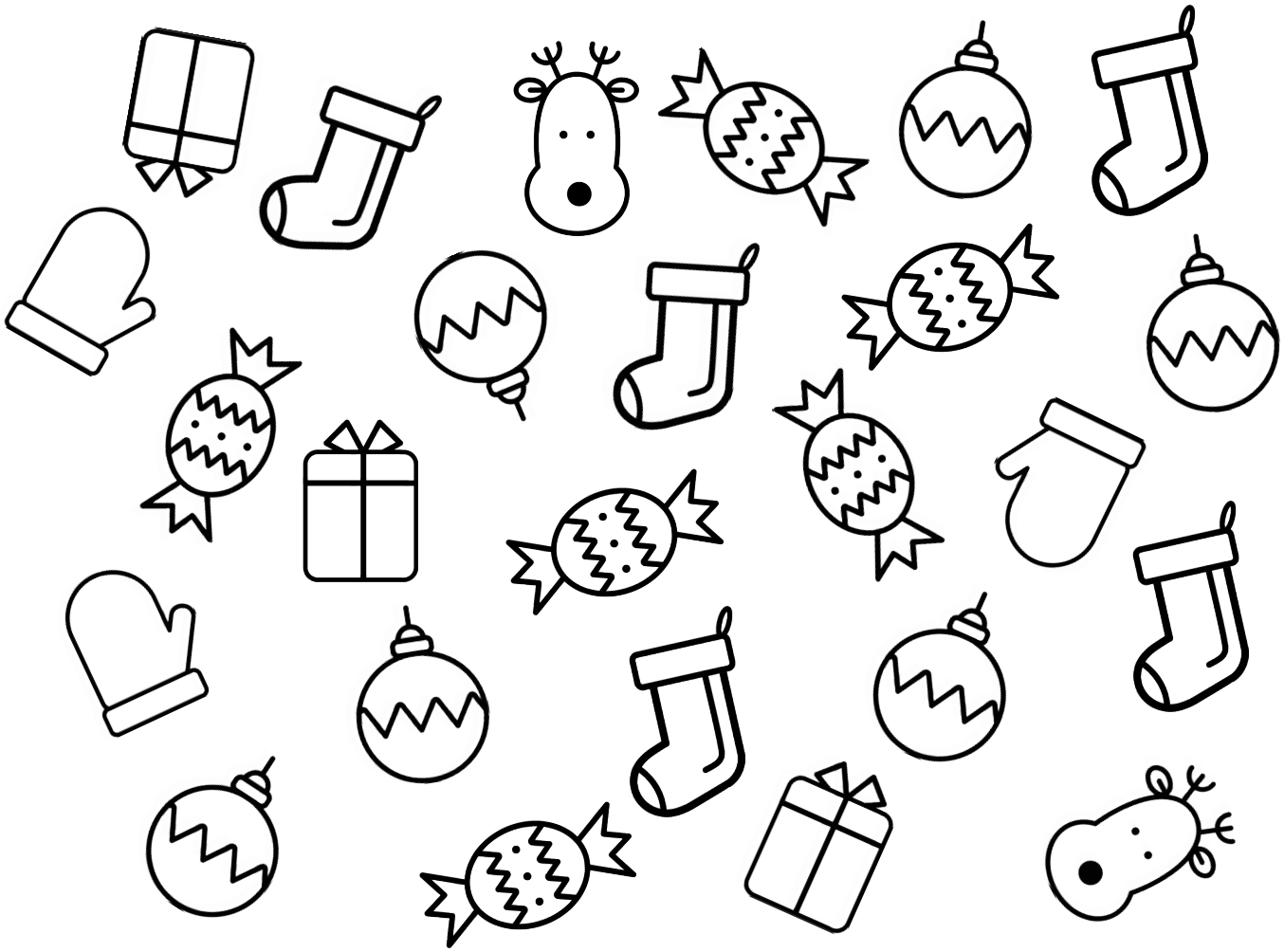

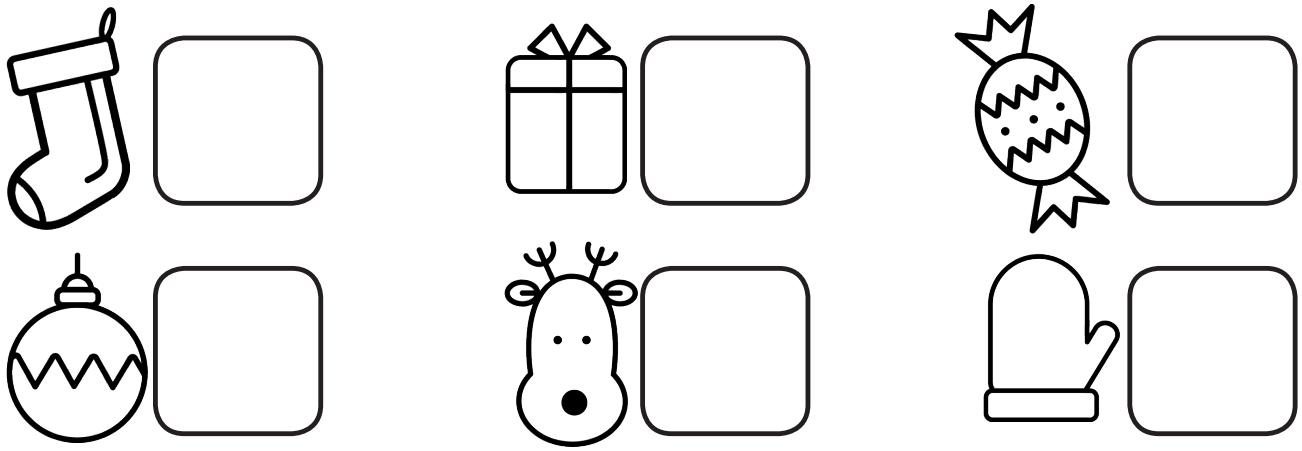

Directions: Count the number of each item above the line and write it in its box below the line.

© 2017 worksheets-to-print.com

Christmas Counting

SOLUTION

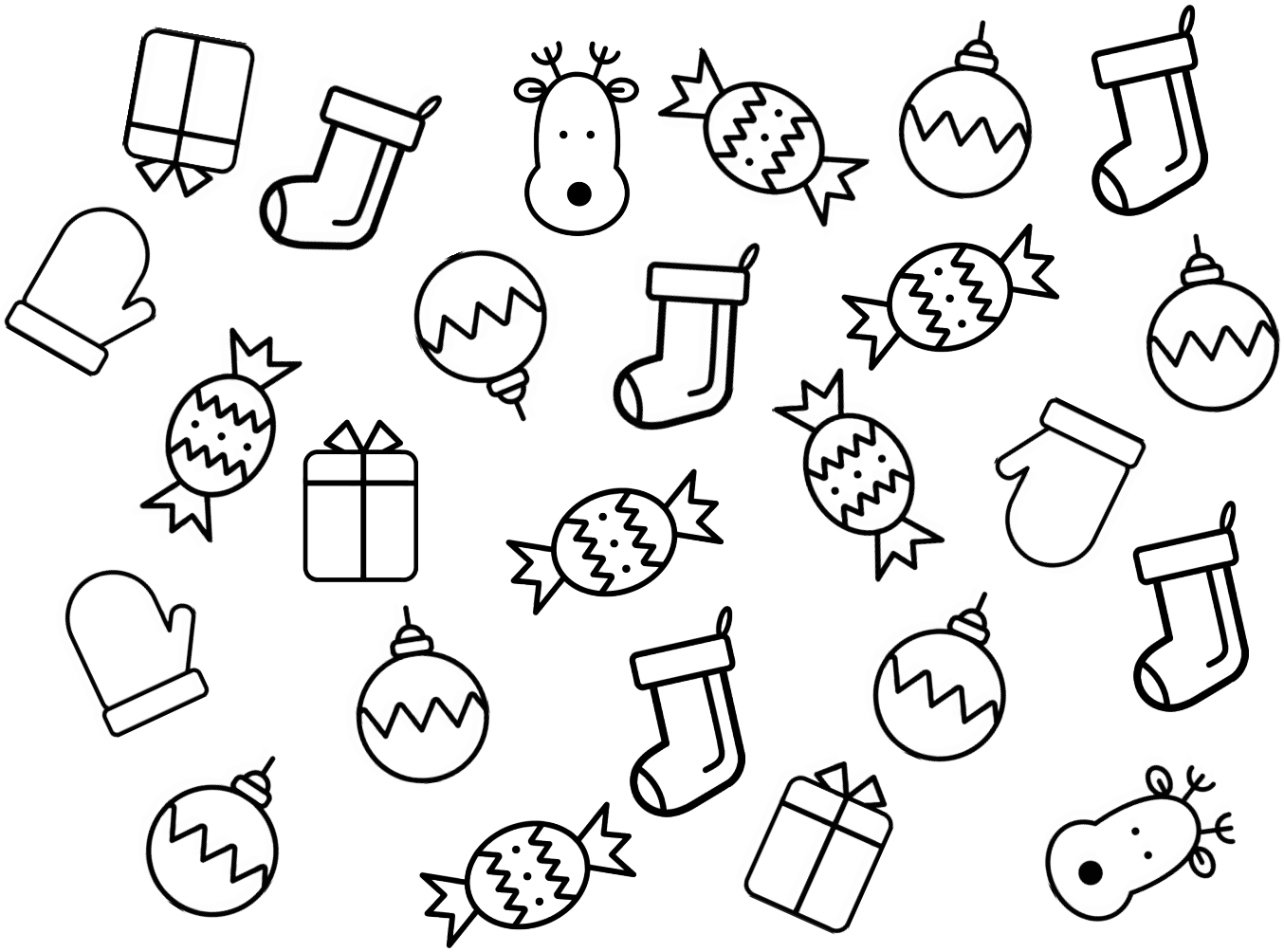

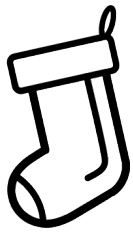 5

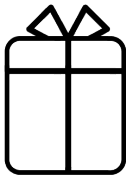 3

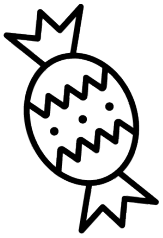 6

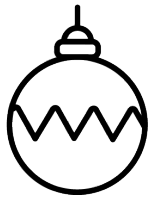 6

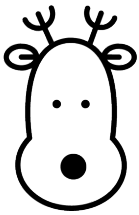 2

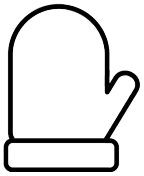 3

© 2017 worksheets-to-print.com