Name _____

Counting at the Zoo

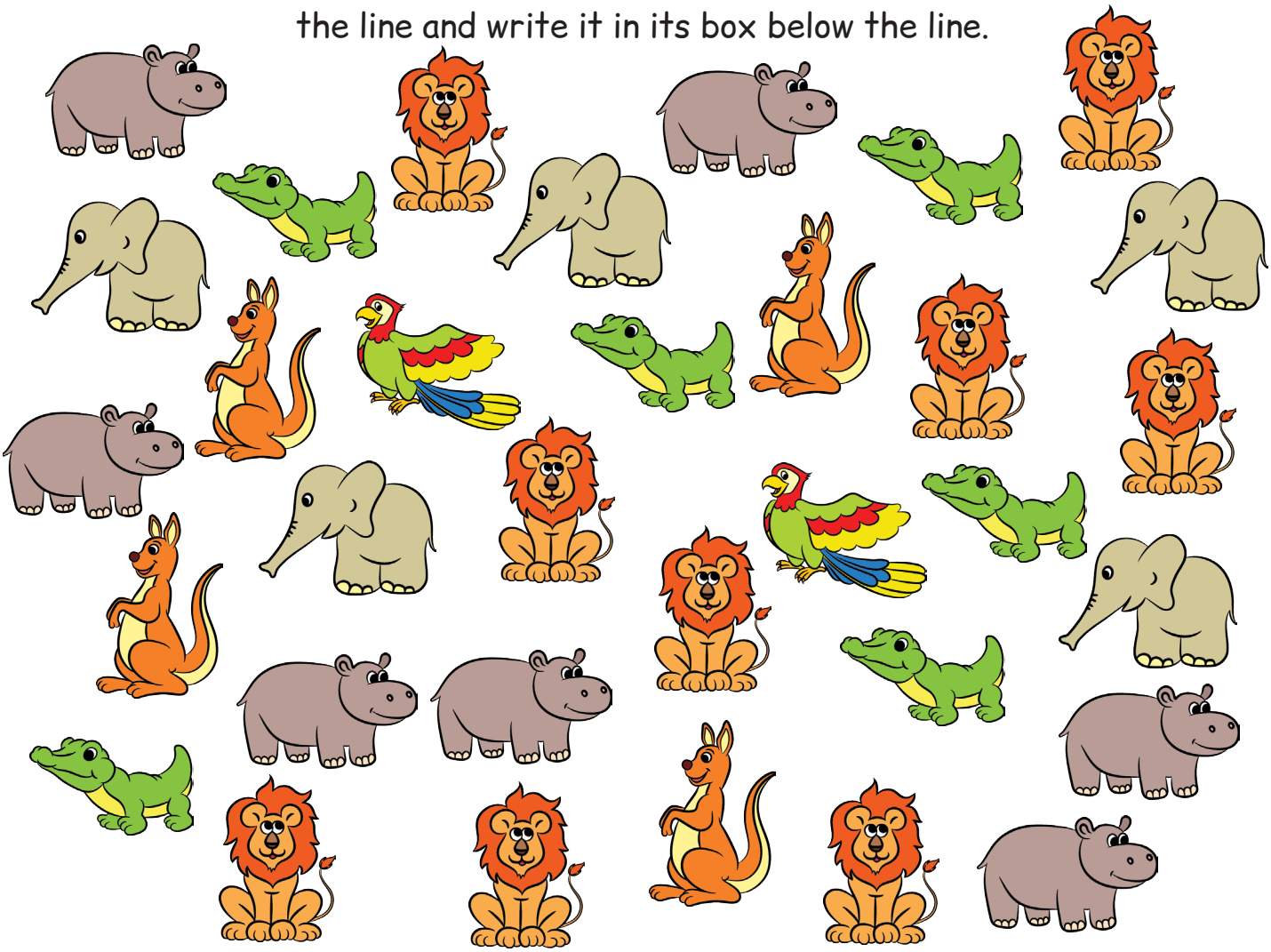

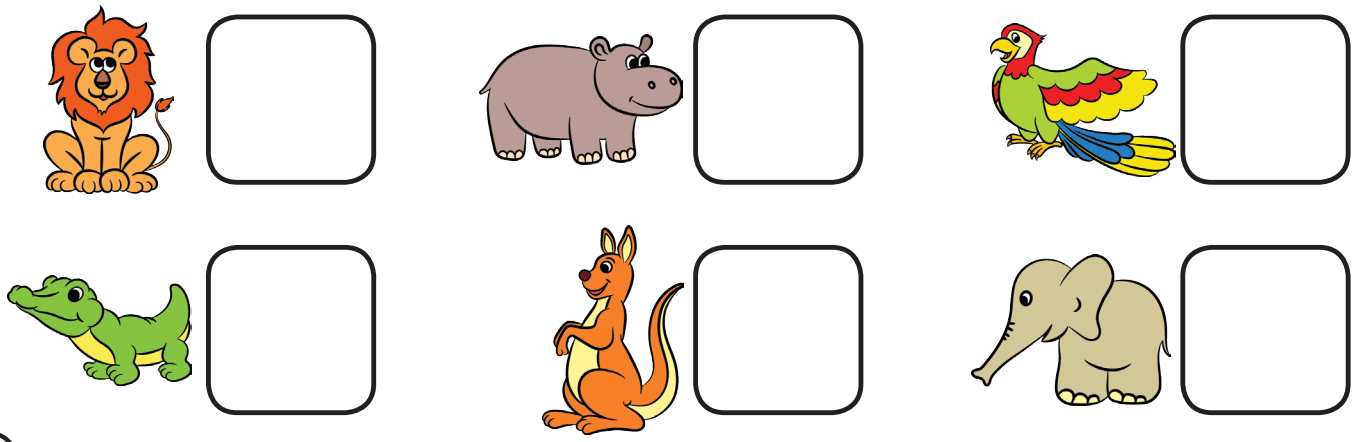

Directions: Count the number of each animal above the line and write it in its box below the line.

© 2017 worksheets-to-print.com

Counting at the Zoo

SOLUTION

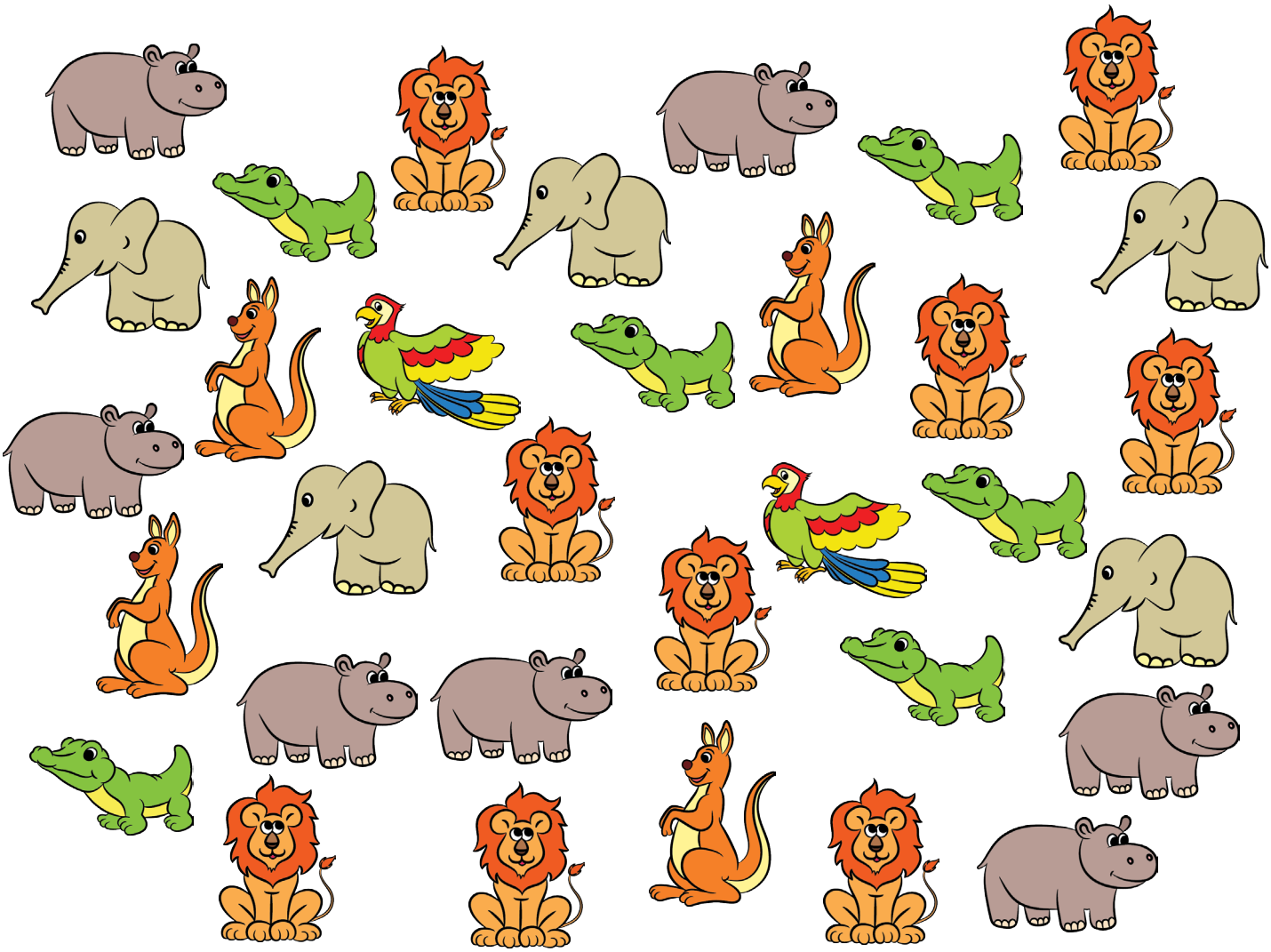

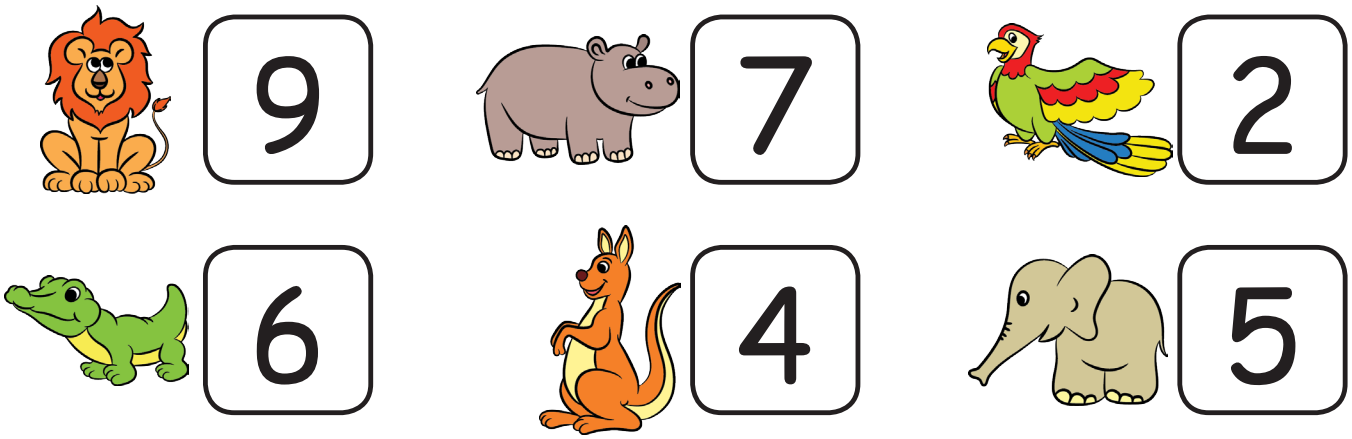

© 2017 worksheets-to-print.com